Exercise 17.2

Question: 1

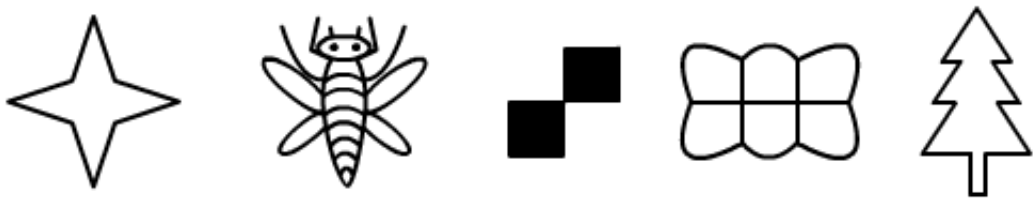

Find the number of line of symmetry in each of the following shapes

(i) (ii) (iii) (iv) (v)

Solution:

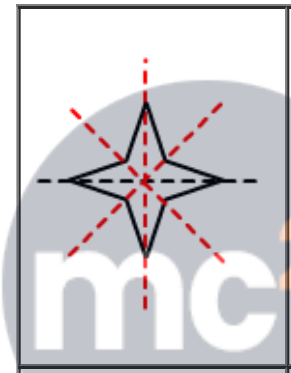	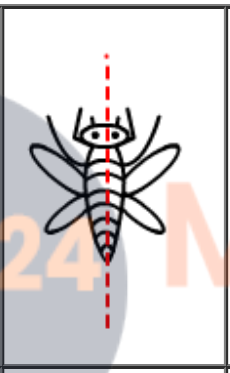	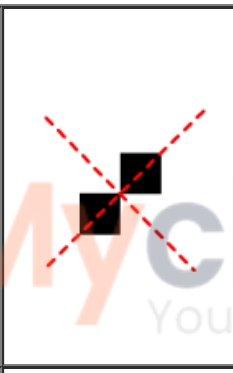	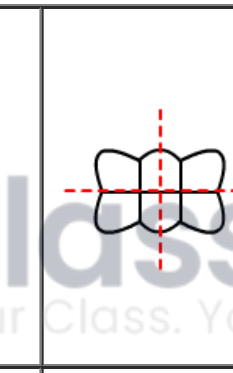	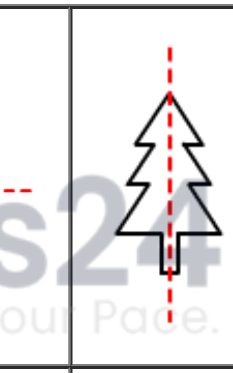
(i)	(ii)	(iii)	(iv)	(v)

mc24 Myclass24 Your Class. Your Pace.

Question: 2

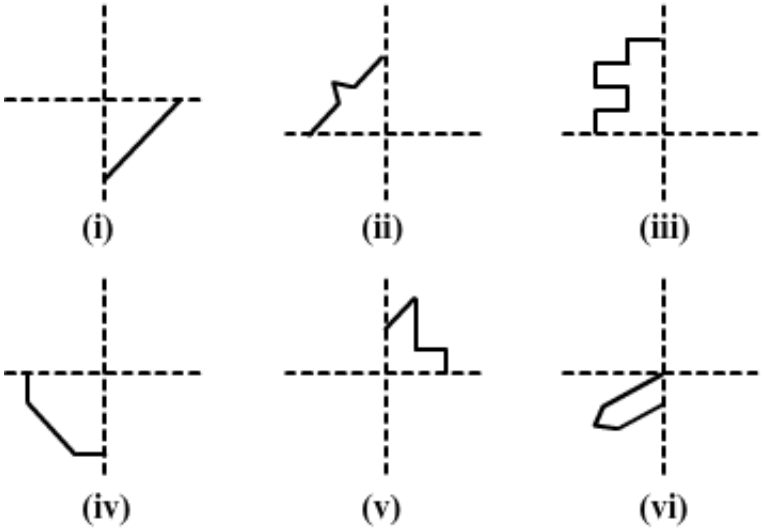

Copy the following drawings on a paper and compute each one of them in such a way that resulting figure has two dotted lines as two lines of symmetry:

Solution:

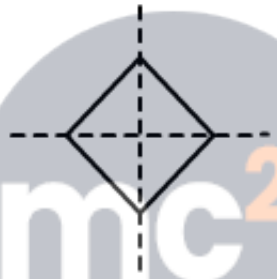	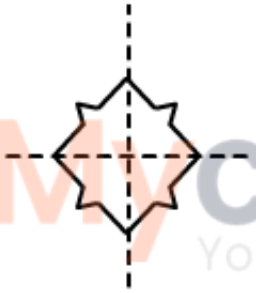	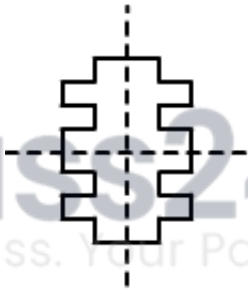
(i)	(ii)	(iii)
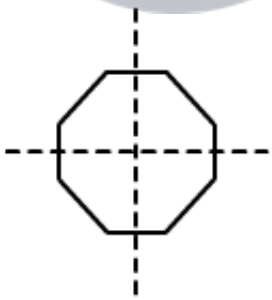	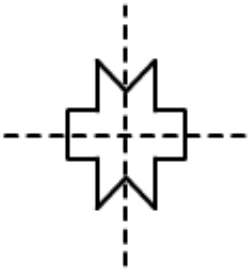	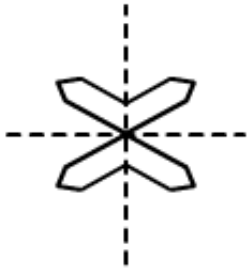
(iv)	(v)	(vi)

mc24 Myclass24 Your Class. Your Pace.